EE 311 Signals and Systems Hwk7

Problems from Textbook

For each of the waveforms in Problems 5.40 and 5.43, determine the Fourier Transform.

Problem 5.40

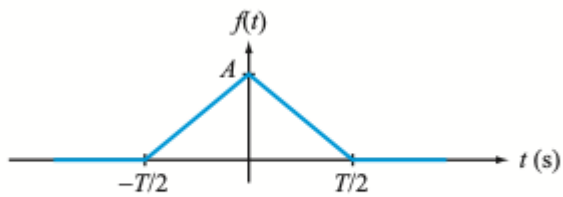

Figure P5.40: Waveform for Problem 5.40.

Problem 5.43 A = 1 and T = 3 s.

A = 10, T = 6 s

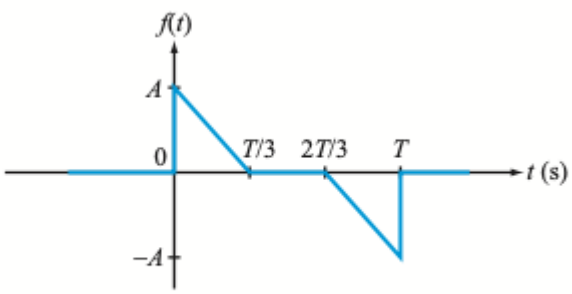

Figure P5.43: Waveform for Problem 5.43.

Problem 5.65 Compute the energy of: $e^{-t}u(t) * sin(t)/\pi t$